Wednesday

Under the Sea Counting

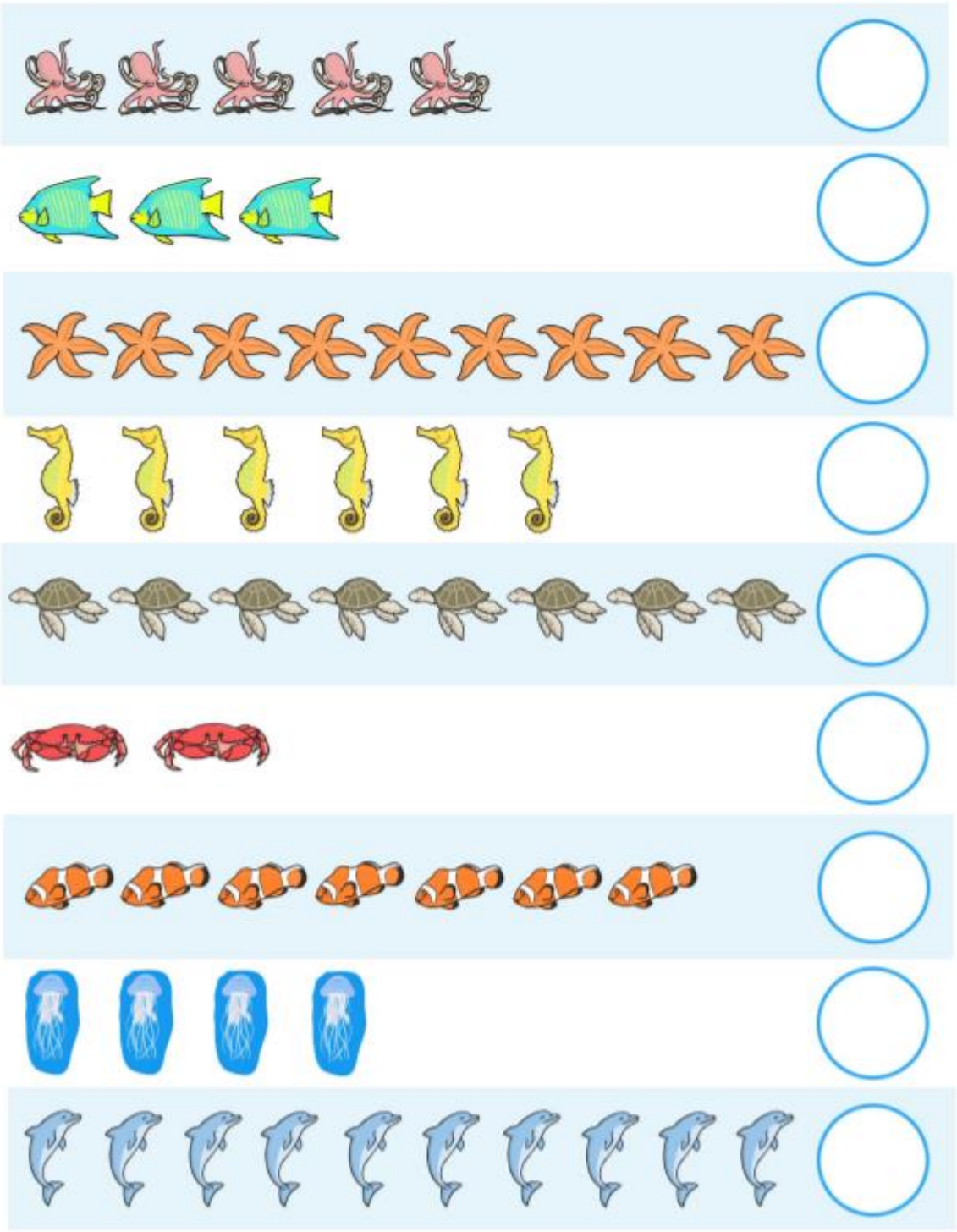

Write how many items there are in the circle.

Under The Sea Addition

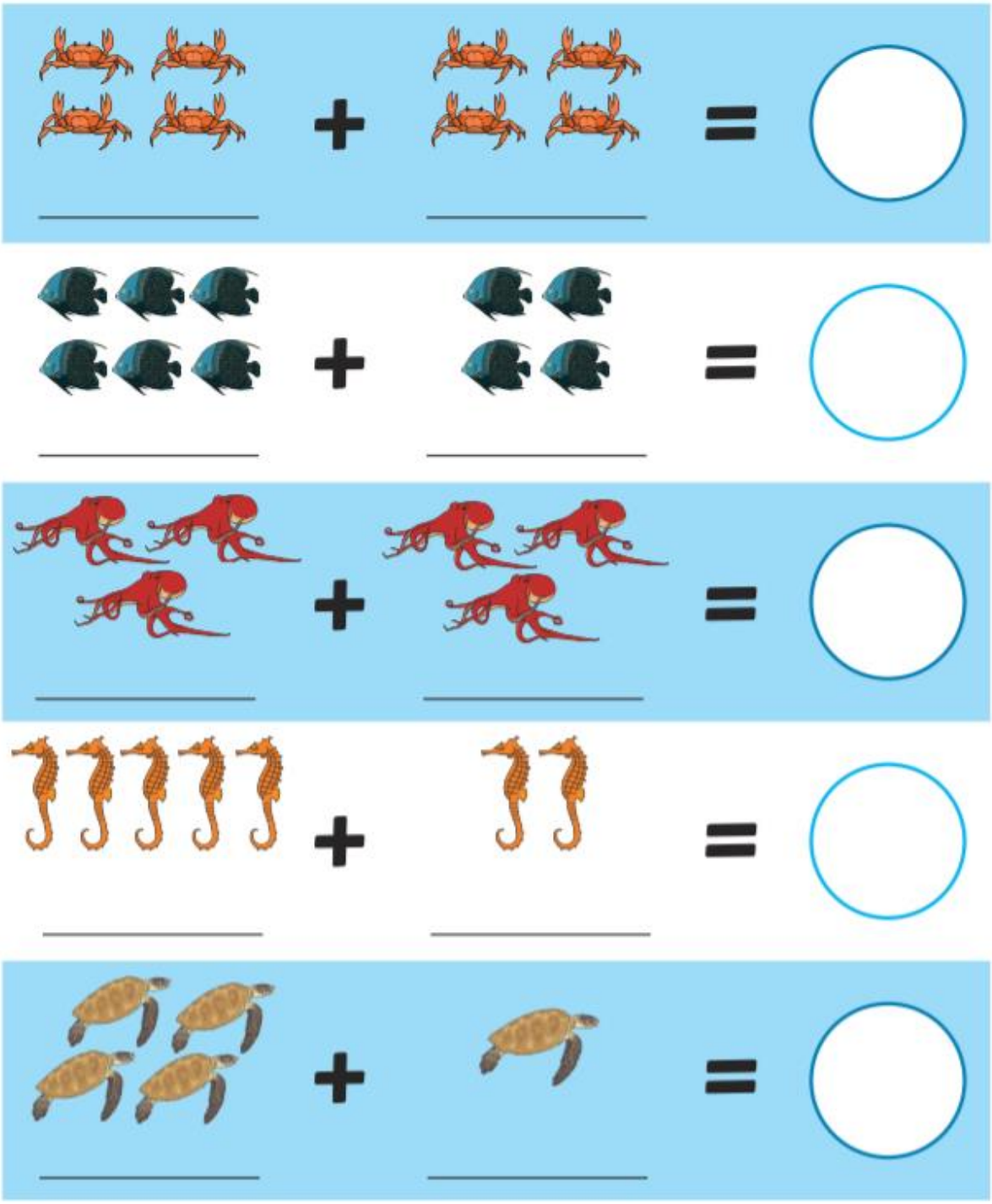

Count the pictures and write down the answers in the circles.

Thursday

Under the Sea
I Spy and Count

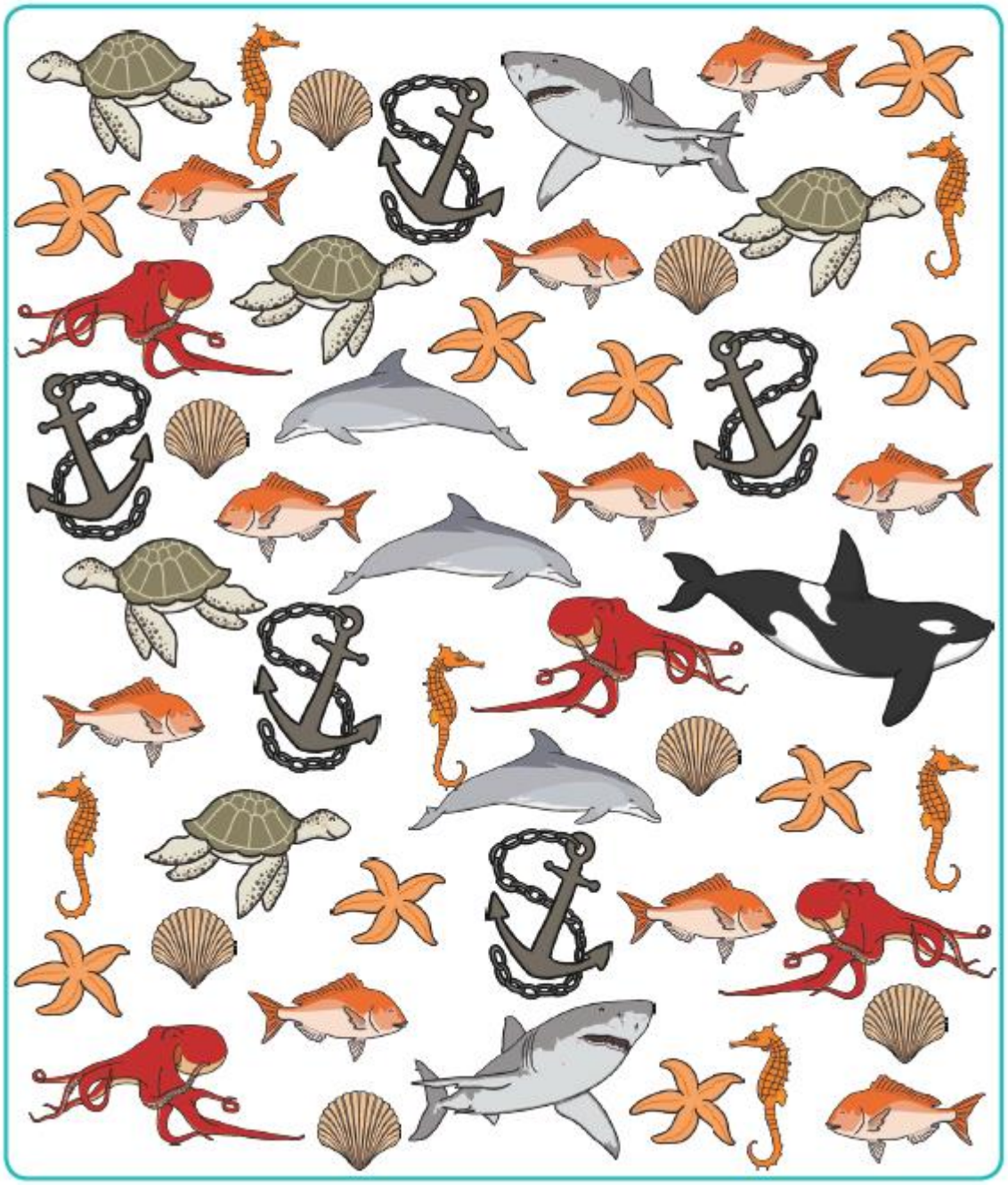

Under the Sea I Spy and Count Checklist

Count the number of each type of under the sea object and write the numeral in the box.

☐ turtles 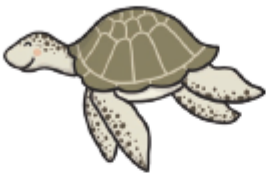

☐ octopus 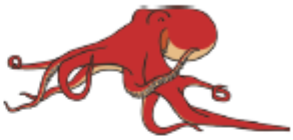

☐ starfish 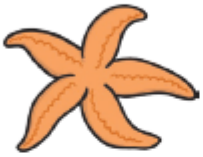

☐ anchors 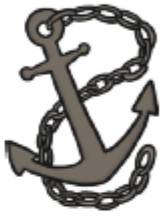

☐ fish 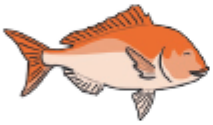

☐ dolphins 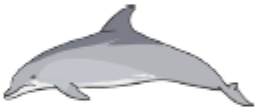

☐ seahorses 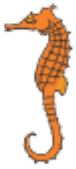

☐ whale 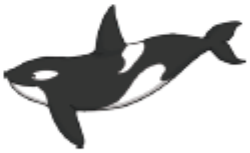

☐ sharks 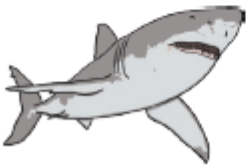

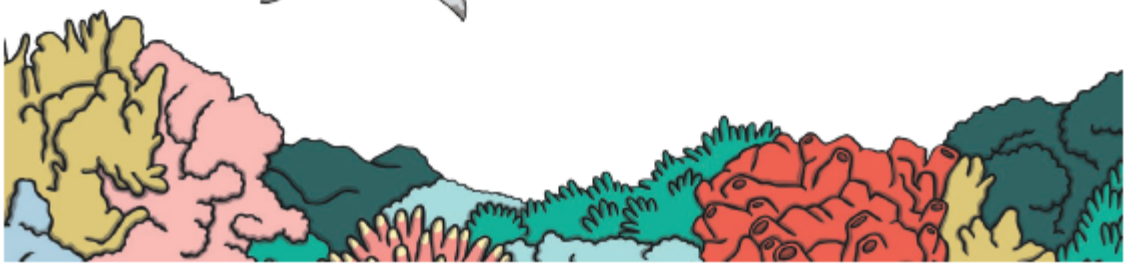

Friday

Under the Sea Count and Colour

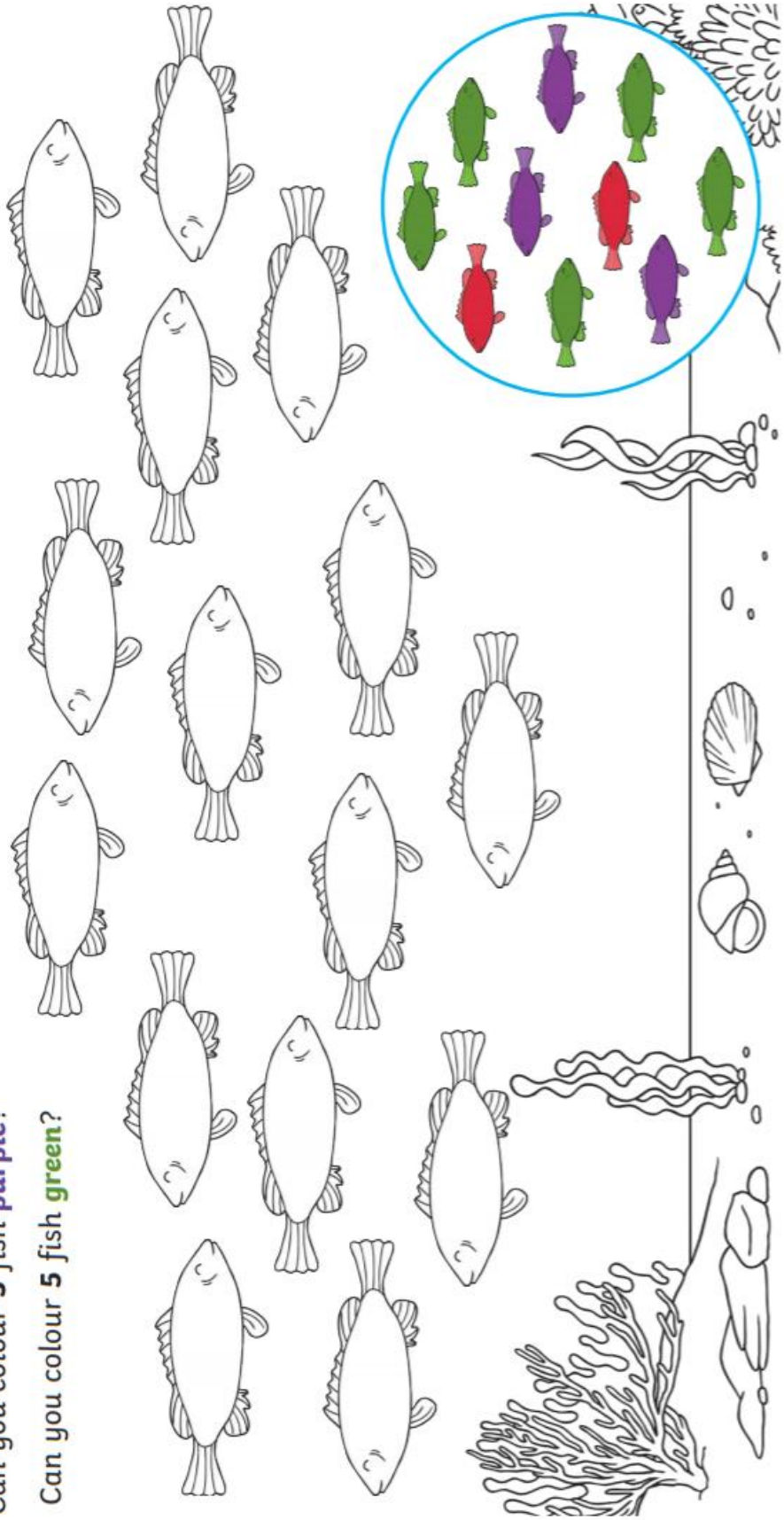

Can you colour **2** fish **red**?

Can you colour **3** fish **purple**?

Can you colour **5** fish **green**?